Who am I?

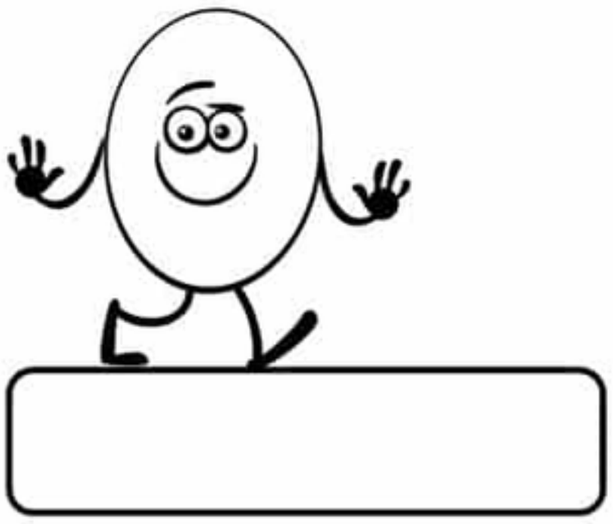

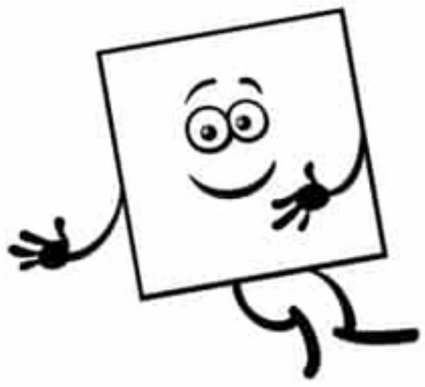

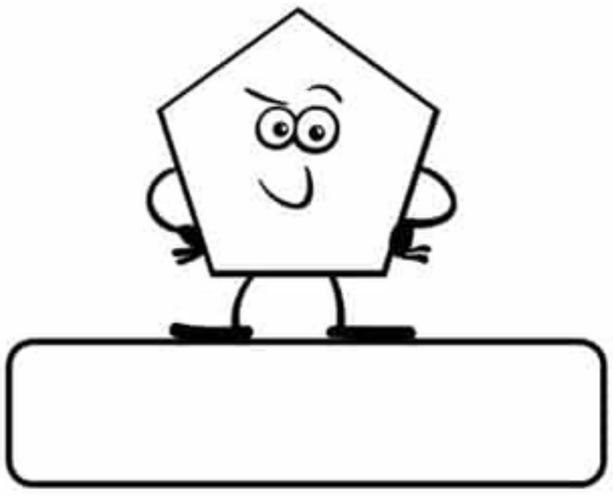

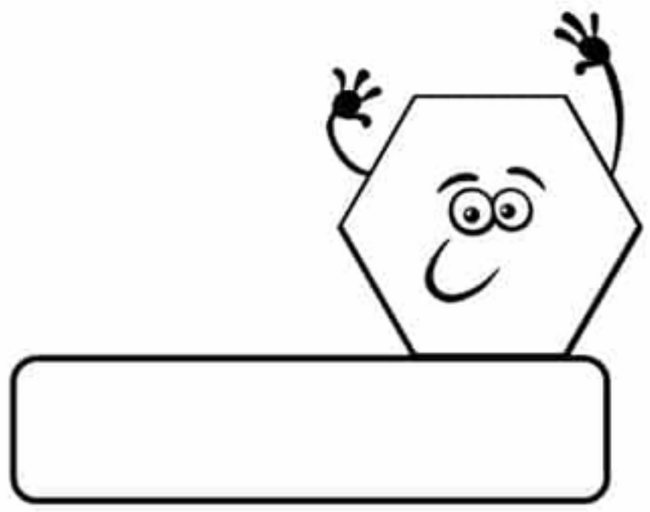

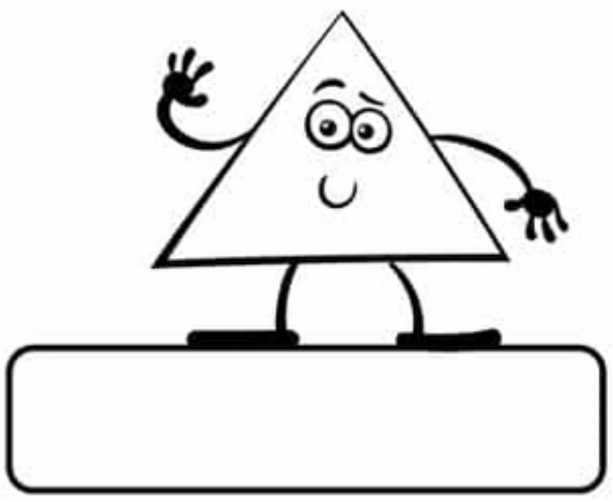

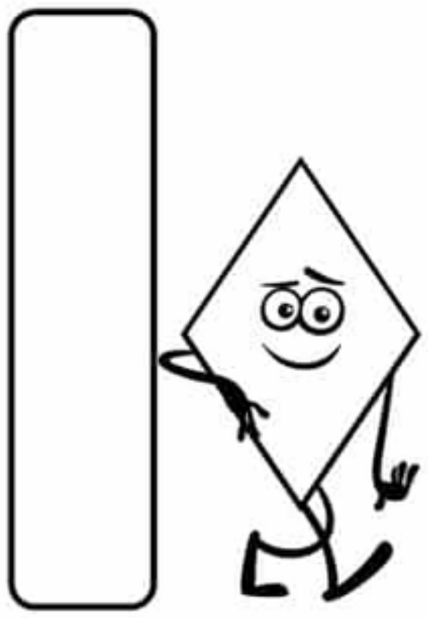

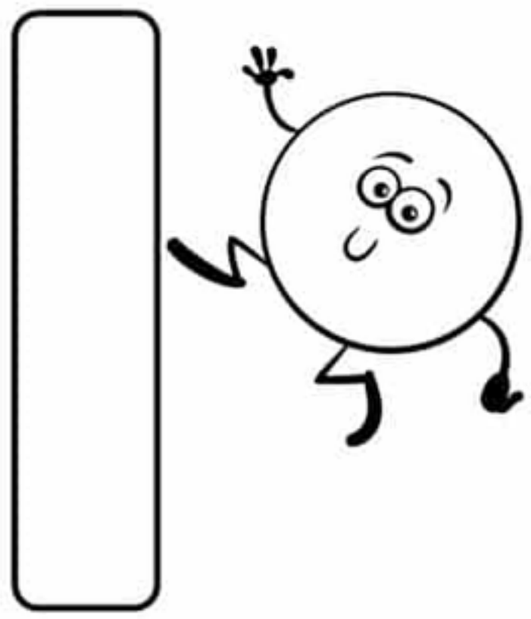

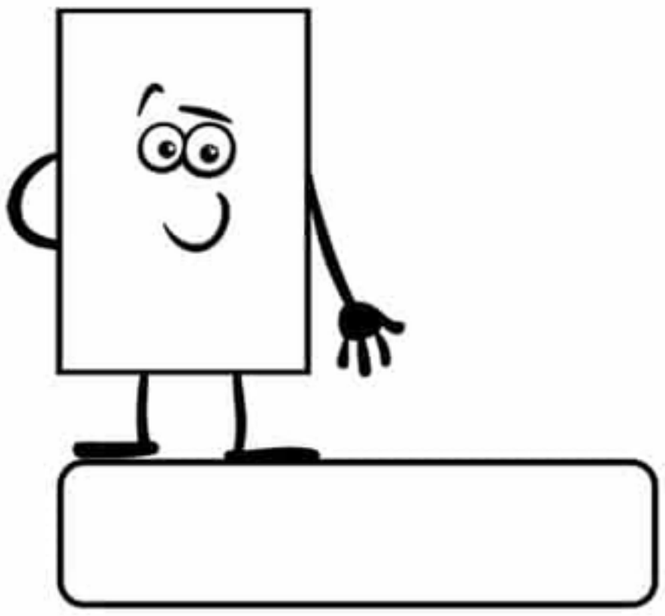

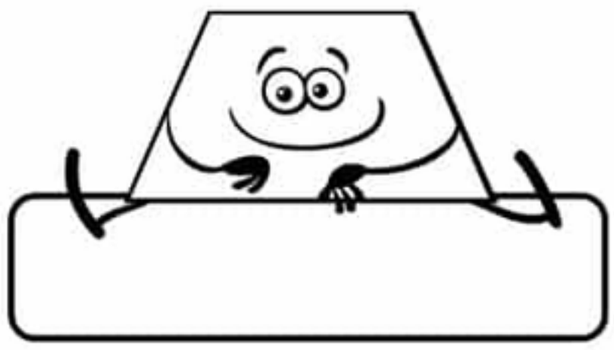

Write the Names of the Shapes.

HEXAGON
TRAPEZOID
RHOMBUS
RECTANGLE
SQUARE
TRIANGLE
PENTAGON
OVAL
CIRCLE

Name: _____

CREATED BY PLANERIUM COPYRIGHT © ALL RIGHTS RESERVED HTTPS://WWW.PLANERIUM.COM